Example 2

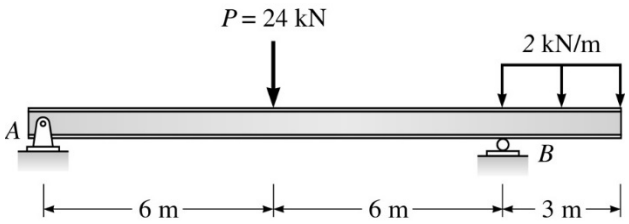

a-1: Find the reactions

Example 2

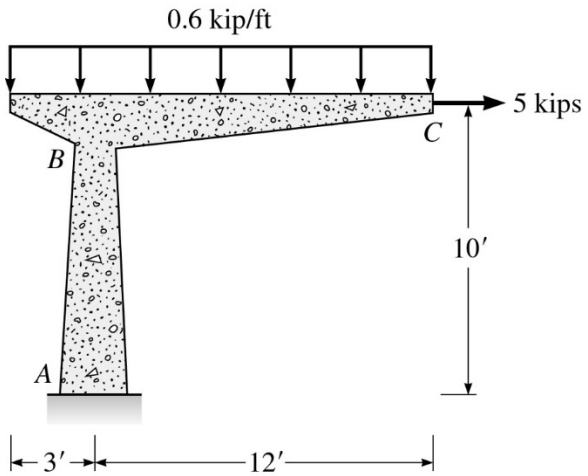

a-2: Find the reactions

Example 2

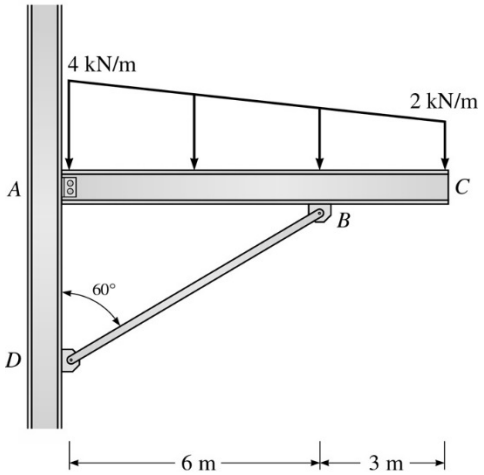

a-3: Find the reactions

Problem 2

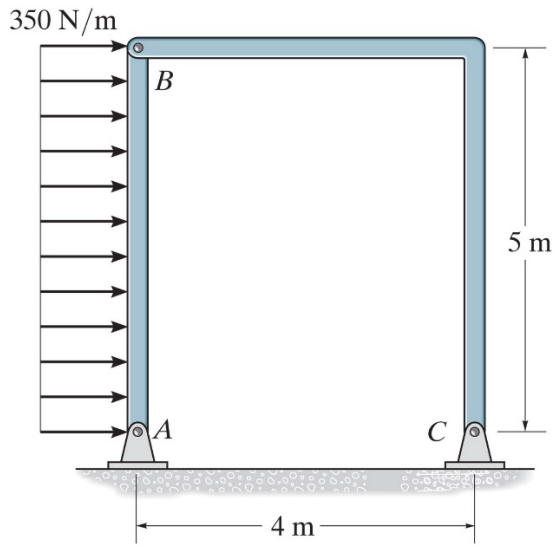

a-4 - Determine the horizontal and vertical reactions at *A* and *C* of the two-member frame.

Example 2

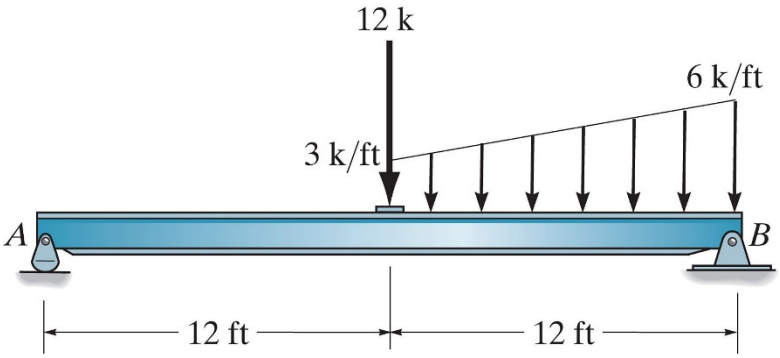

a-5: Find the reactions

Problem 2

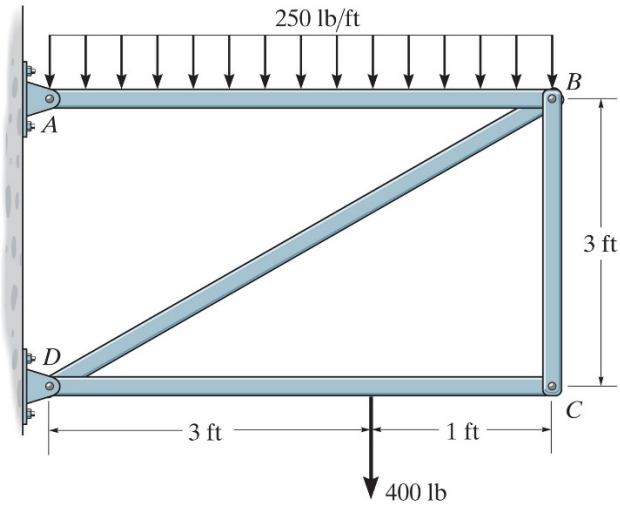

a-6: Find the reactions at *A* and *D*.

Problem 2

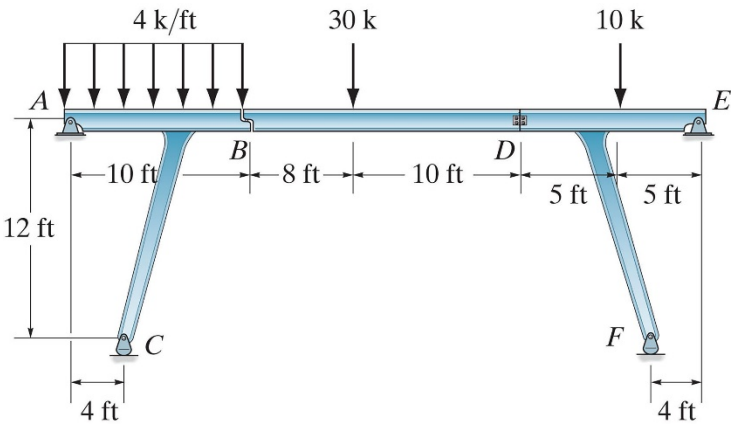

a-7: Find the reactions at *A* and *D*.

Problem 2

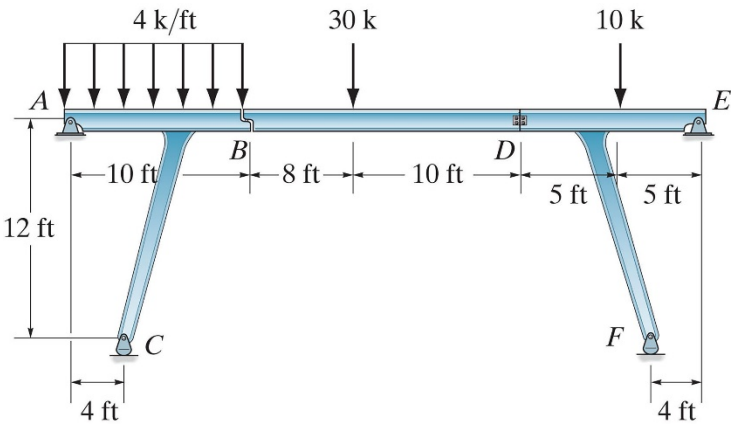

a-7: Find the reactions at *A* and *D*.